2024 WSRBA Royalty Prince & Princess Test

TRUE OR FALSE

Circle the correct answer.

T F 1. There are 14 recognized breeds of cavies.

T F 2. An English Lop's ears need to be a minimum of 21 inches in length.

T F 3. Sunlight is a good disinfectant.

T F 4. Palominos come in two varieties - golden and lynx.

T F 5. Cavies need Vitamin C to prevent scurvy.

T F 6. The animals in a meat pen must all be the same sex.

T F 7. B.O.B. stands for Best of Breed.

T F 8. Six breeds of cavies have rosettes or crests on them.

T F 9. Washington is a part of ARBA's District 2.

T F 10. A senior cavy must weigh over 32 ounces.

T F 11. Belgian Hares are recognized in two showroom varieties - rufus and tan.

T F 12. Cavies can be tattooed instead of tagged for identification.

T F 13. It's best to keep cavies on wire bottom cages.

T F 14. Dwarf Papillon is the newest recognized breed.

T F 15. Rex rabbits have standing fur.

T F 16. Belly color is the color of the underside of the rabbit.

T F 17. A male cavy is a boar.

T F 18. A belly band can be found on a Brindle colored cavy.

T F 19. Rabbits have four toes on each of the back feet.

T F 20. The crown on a rabbit is found on some Lop Breeds.

_____ correct × 3 points each= _____/ 60

MULTIPLE CHOICE
Circle the correct answer.

1. How much does it cost to register a rabbit?

   $4 $5 $6 $7

2. What is the minimum age for showing in an ARBA youth show?

   5 years old 6 years old 7 years old 8 years old

3. How long is a female cavy pregnant for?

   28 - 32 days 45 - 50 days 56 - 62 days 68 - 72 days

4. How many districts are in the ARBA?

   7 9 11 13

5. Which of these cavy breeds does not have a satin-coated counterpart?

   Abyssinian Peruvian Teddy Coronet

6. Which of these is the marking on the face of the Dutch?

   Blaze Undercut Saddle Stop

7. Which type of fur can be collected and spun into yarn?

   Satin Wool Normal Rex

8. This is the overall physical state of a rabbit in relation to its health, cleanliness, fur, and grooming.

   Bloom Finish Prime Condition

9. A rabbit under 6 months of age is a:

   Junior Intermediate Senior

10. What ear should a rabbit be tattooed in for showing?

    Right Left Either Both

11. What is it called when a rabbit has misaligned teeth?

    Mastitis Conjunctivitis Malocclusion Snuffles

12. A rabbit must have at least how many Grand Champion legs in order to get a Grand Champion certificate?

    2 3 4 5

13. This is when you separate a female and her young so they can no longer nurse.

    Kindling Weaning Orphaning Fostering

___ correct x 2 pts. each = ___ / 26

FILL IN THE BLANKS

Write the correct answer on the line.

1. What does WSRBA stand for? _____
2. What ear does the identification tattoo or tag go in? _____
3. How many animals are needed in a class to earn a leg? _____
4. What does BOV stand for? _____
5. An extra toe on the inside of the front legs. _____
6. A baby cavy is called a _____
7. What does ARBA stand for?_____
8. A rabbit under 6 months of age is called? _____
9. A rabbit family record is called a _____
10. It takes a pregnant cavy _____ days to have babies.
11. A French Angora has _____ fur type.
12. A father rabbit is called a _____
13. What fur type is when the coat of fur quickly returns to its smooth normal position when you stroke from the hindquarters to the shoulders? _____
14. A _____ is a meat rabbit that weighs between 3.5 and 5.5 pounds.
15. A Peruvian cavy's coat has _____ sweeps covering the hindquarter area.
16. TSW stands for _____
17. How many rabbit eye colors are there? _____
18. A Checkered Giant has what body type? _____

_____ correct × 2 points each= _____/ 36

RABBIT BODY PARTS

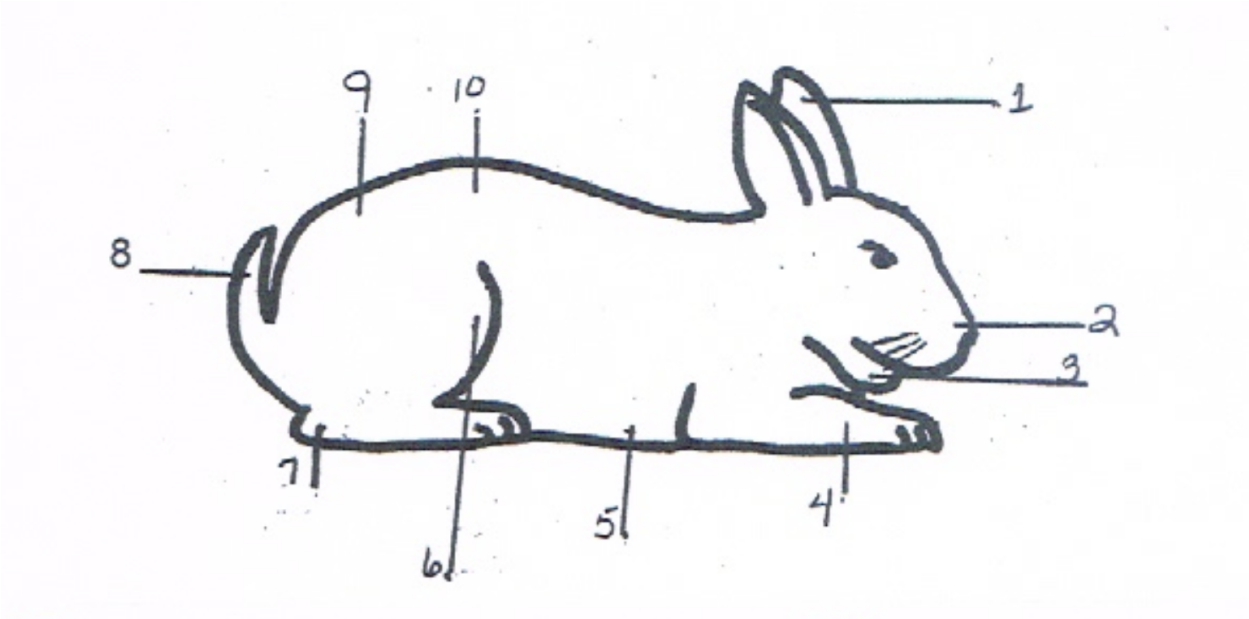

Match the name of each body part to its number on the drawing.

1. _____ Loin
2. _____ Dewlap
3. _____ Foreleg
4. _____ Belly
5. _____ Nose
6. _____ Rump
7. _____ Hock
8. _____ Tail
9. _____ Ear
10. _____ Stifle

_____ correct × 3 points each= _____/ 30

CAVY BODY PARTS

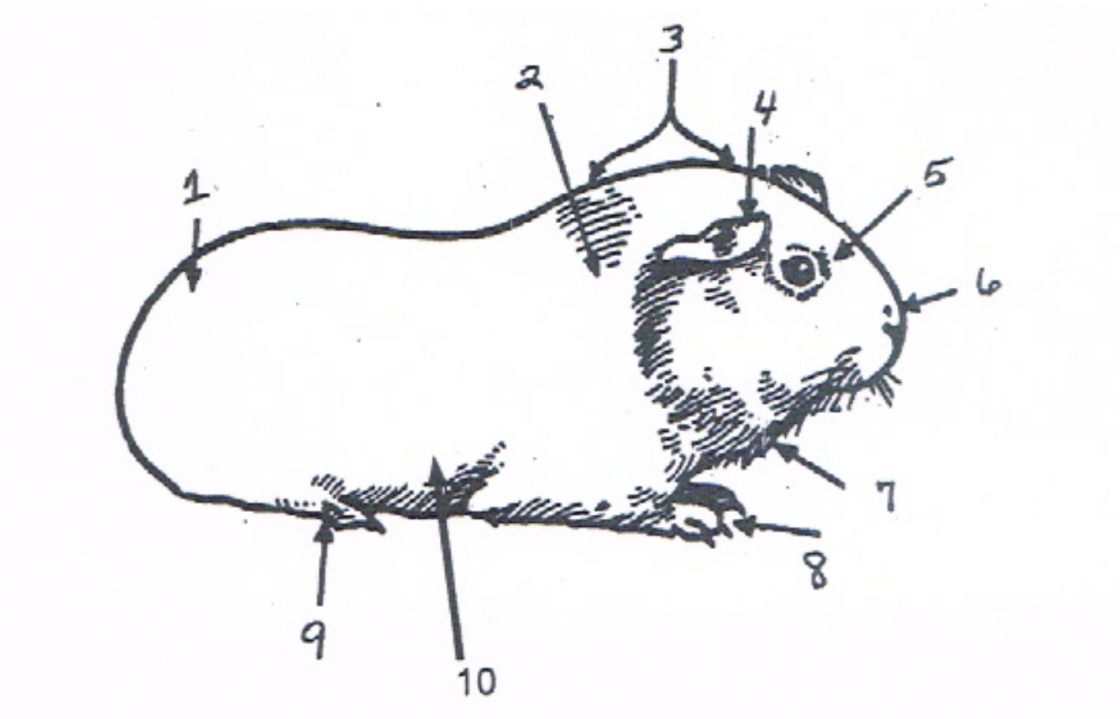

Match the name of each body part to its number on the drawing.

1. _____ Chest
2. _____ Fore Feet
3. _____ Crown
4. _____ Belly
5. _____ Nose
6. _____ Hindquarters
7. _____ Eye
8. _____ Hind Feet
9. _____ Ear
10. _____ Shoulders

_____ correct × 3 points each= _____/ 30

RABBIT BODY TYPES

Look at each picture and write the body type of the animal in the photo.

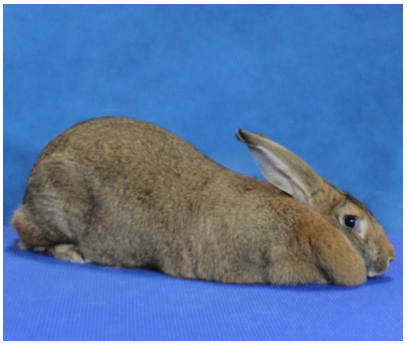 _____	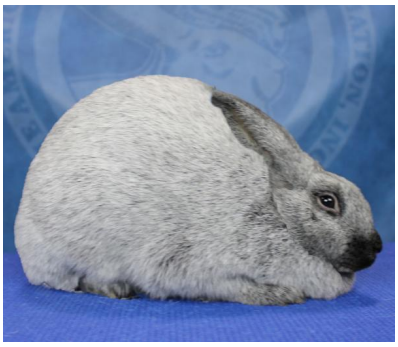 _____
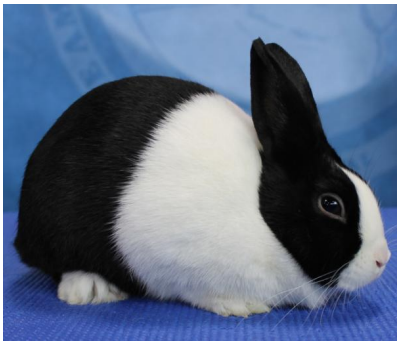 _____	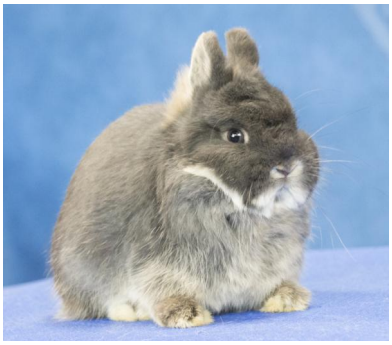 _____
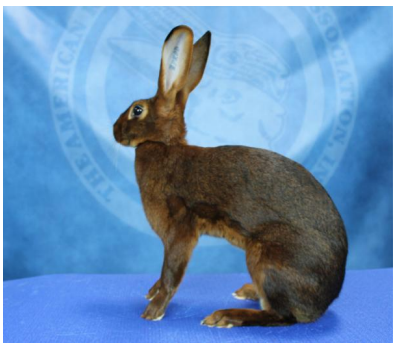 _____	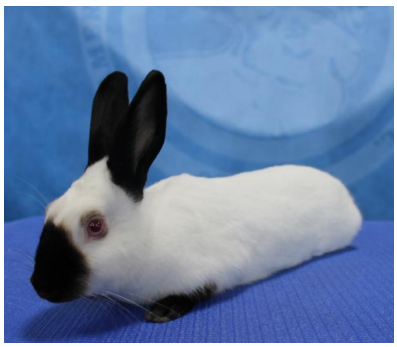 _____

___ correct × 3 pts. each = ___ / 18